5 a Day

KS1 Maths SATs Daily Practice

Booklet 1

Name:

_____

Name: Date:

KS1 Maths SATs Daily Practice – Day 1

1. 13 + ☐ = 20

2. Fill in the missing numbers.

☐ 97 98 99 ☐ ☐

3. Apples cost 5p each. Kim spent 20p on apples. How many apples did she buy?

☐ apples

4. 37 – 10 = ☐

5. $\frac{1}{2}$ of 18 = ☐

Name: _____ Date: _____

KS1 Maths SATs Daily Practice – Day 2

1. 30 ÷ 5 = ☐

2.

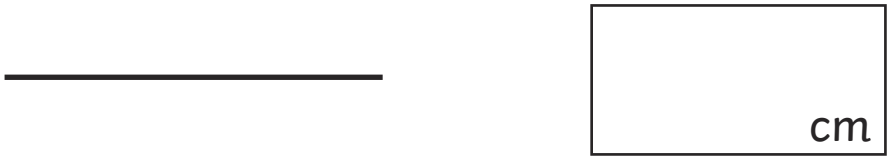

Use a ruler to measure the length of this line in centimetres (cm).

3.

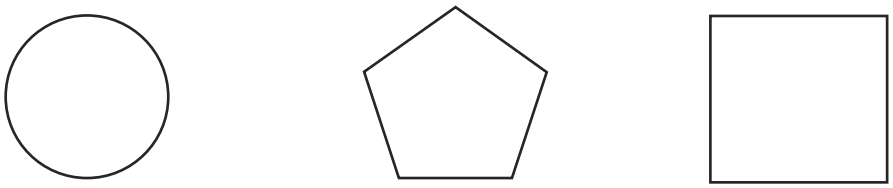

Name these 2D shapes.

a) _____ b) _____ c) _____

4. 4 × 2 = ☐

5. 70 + ☐ = 75

Name: _____ Date: _____

KS1 Maths SATs Daily Practice – Day 3

1.

a)

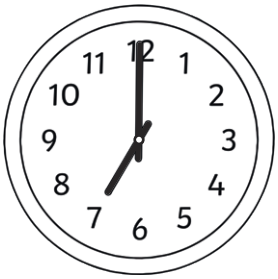

What is the time? _____

b) What number will the minute hand point to when it is half past 7?

_____

2.

Write the number 15 in words.

_____

3.

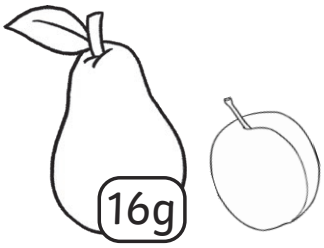

The plum is half the weight of the pear. If the pear weighs 16g, how heavy is the plum?

g

4.

40 = ☐ × 10

5.

100 − 1 = ☐

Name: Date:

KS1 Maths SATs Daily Practice – Day 4

1.

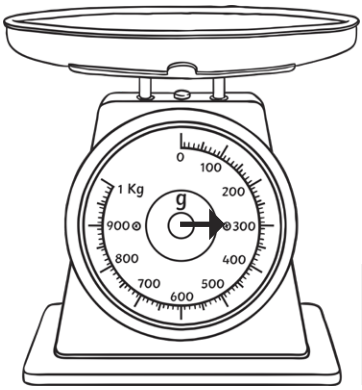

Write the mass shown on the scales.

g

2.

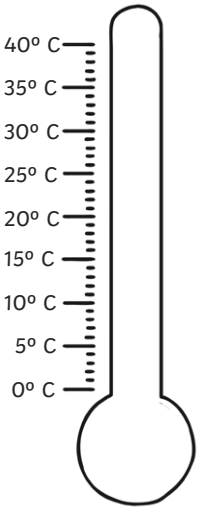

Mark 22°C on the thermometer.

3. Tom buys an ice cream for 85p. He pays with a £1 coin. How much change does he receive?

4. ☐ + 70 = 78

5. 13 – 0 = ☐

Name: _____ Date: _____

KS1 Maths SATs Daily Practice – Day 5

1.

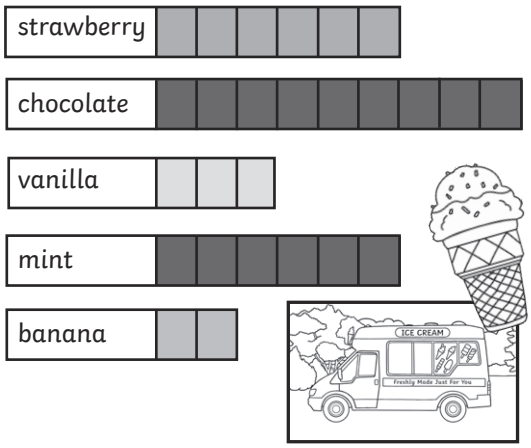

Favourite Ice Cream Flavours

a) How many more people preferred vanilla ice cream than banana ice cream?

_____

b) How many people were asked what their favourite ice cream flavour is?

_____

2.

Circle the even numbers.

2 3 5 8 14 17

3.

Using only **two** of these digit cards:

8 **1** **5** **9**

a) What is the highest number you can make? _____

b) What is the smallest number you can make? _____

4.

8 + 6 + 2 = ☐

5.

62 − 7 = ☐

Name: _____ Date: _____

KS1 Maths SATs Daily Practice – Day 6

1. In Maple Class, 12 children bring a packed lunch and 16 children have school dinners.

a) How many children are in the class in total?

_____

b) What is the difference between the number of children with a packed lunch and the number of children having school dinners?

_____

2. Name the 3D shape that has 12 edges that are all the same length, 8 vertices and 6 square-shaped faces.

_____

3.

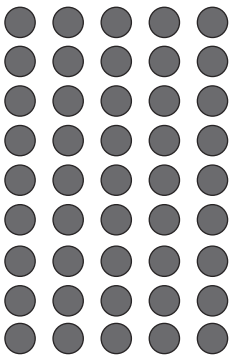

Complete the fact family to match this array.

9 × 5 = ☐ ☐ ÷ ☐ = ☐

☐ × ☐ = ☐ ☐ ÷ ☐ = ☐

4. 3 + 3 + 3 + 3 = ☐

5. 57p + 25p = ☐

Name: Date:

KS1 Maths SATs Daily Practice – Day 7

1. A baker has made 50 cookies. He divides them equally between 5 bags. How many cookies are in each bag?

2.

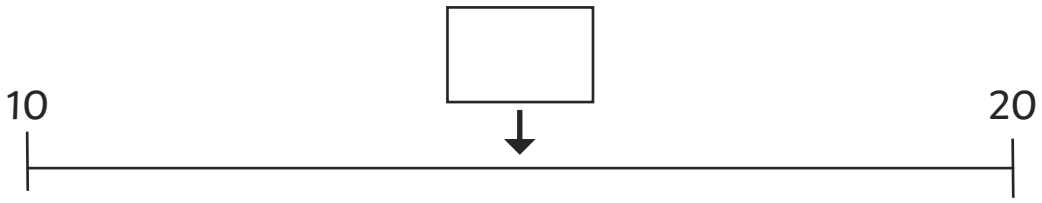

Identify the number the arrow is pointing to on the number line.

3.

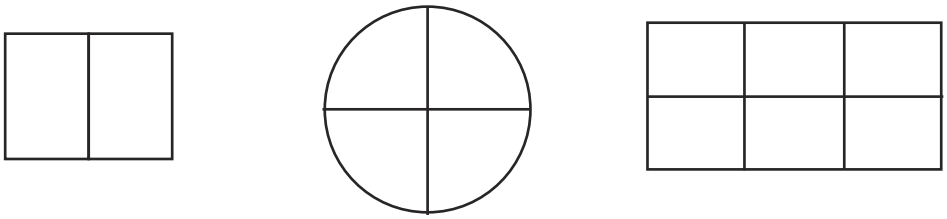

Shade $\frac{1}{2}$ of each of these shapes.

4. 40 + 60 = ☐

5. ☐ = 3 × 2

KS1 Maths SATs Daily Practice **Answers**

Day 1 Answers	
Q1.	**7**
Q2.	**96, 100, 101**
Q3.	**4 apples**
Q4.	**27**
Q5.	**9**

Day 2 Answers	
Q1.	**6**
Q2.	**6cm**
Q3.	**a) circle** **b) pentagon** **c) square**
Q4.	**8**
Q5.	**5**

Day 3 Answers	
Q1.	**a) 7 o'clock** **b) 6**
Q2.	**fifteen**
Q3.	**8**g
Q4.	**4**
Q5.	**99**

Day 4 Answers	
Q1.	**300g**
Q2.	**The thermometer should be shaded up to second interval marks after the labelled 20°C interval on the thermometer scale.**
Q3.	**15p**
Q4.	**8**
Q5.	**13**

Day 5 Answers	
Q1.	**a) 1 person** **b) 26 people**
Q2.	**2, 8,1 4**
Q3.	**a) 98** **b) 15**
Q4.	**16**
Q5.	**55**

visit twinkl.com

KS2 Maths SATs Daily Practice **Answers**

Day 6 Answers	
Q1.	**a) 28 children** **b) 4**
Q2.	**cube**
Q3.	**9 × 5 = 45 45 ÷ 5 = 9** **5 × 9 = 45 45 ÷ 9 = 5**
Q4.	**12**
Q5.	**82p**

Day 7 Answers	
Q1.	**10 cookies**
Q2.	**15**
Q3.	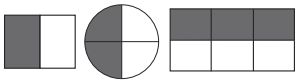
Q4.	**100**
Q5.	**6**

visit twinkl.com